Name: _____ Date: _____

MATHS –Summer Holidays Revision Pack

Year 11-Foundation

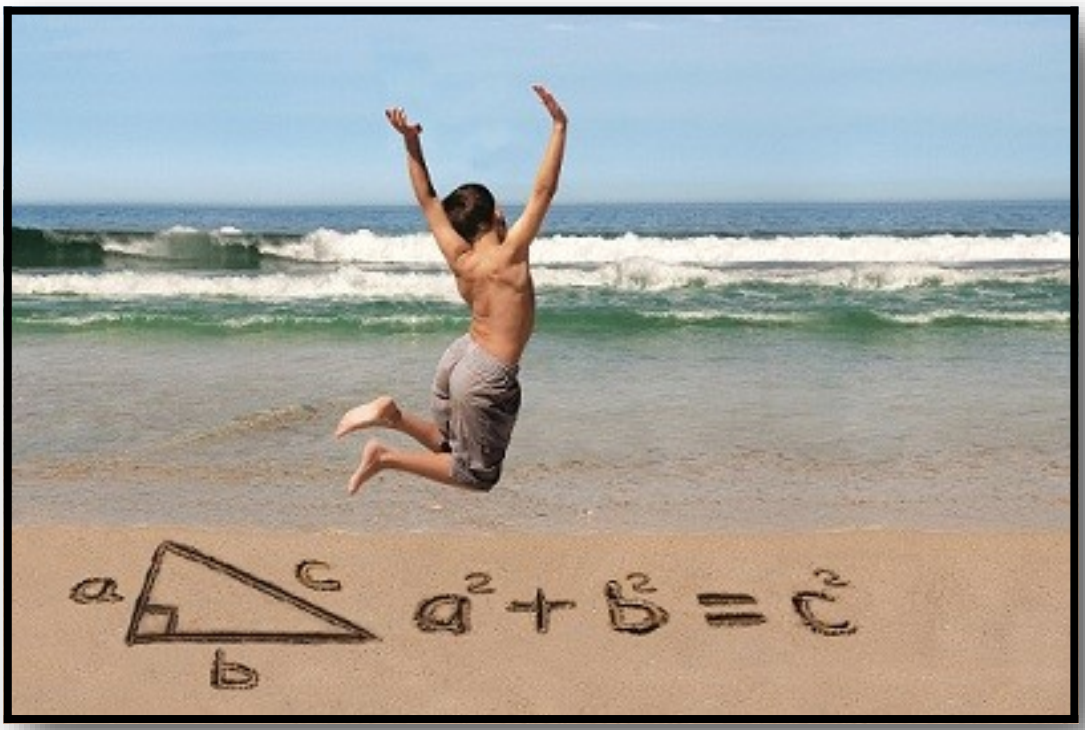

Teacher's Assessment

Red	Amber	Green

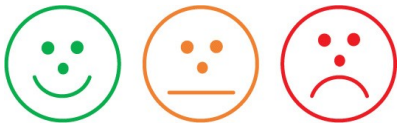

Self-Assessment

My Parent/Carer Comment::

My Teacher Comment:

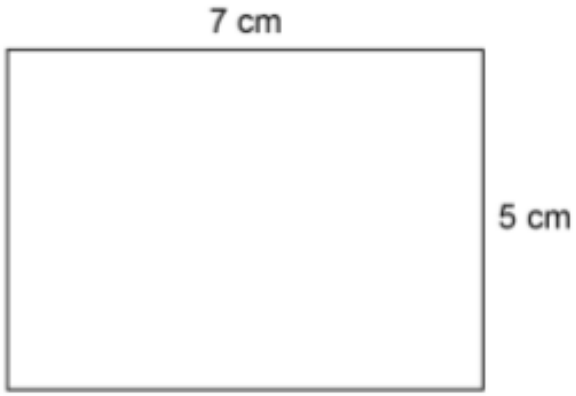

1 Here is a rectangle.

Not drawn accurately

Work out the perimeter.

Circle your answer.

12 cm 24 cm 35 cm 70 cm

2 Circle the number **greater** than –0.9

–0.901 –0.89 –0.91 $-\frac{9}{10}$

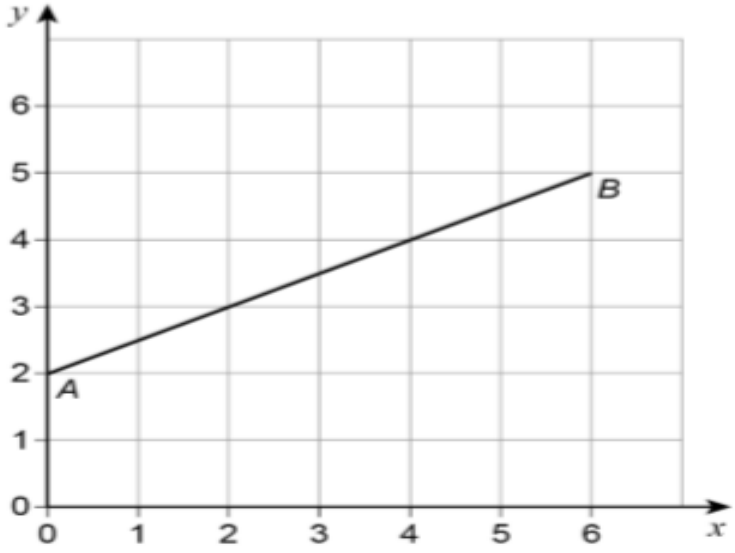

3 Line AB is shown on the grid.

A is the point (0, 2)

B is the point (6, 5)

(a) Work out the coordinates of the midpoint of the line AB.

Answer (_____ , _____)

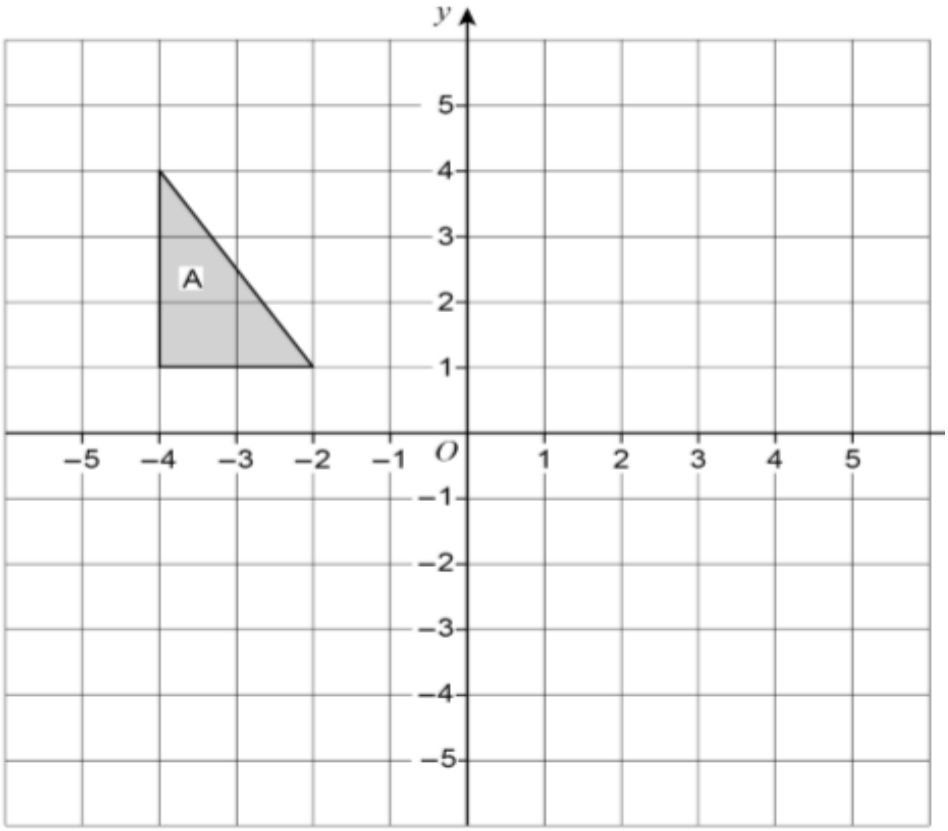

4 Reflect shape A in the x-axis.

5 The table shows the number of messages Sam received each day for five days.

	Messages	
	Number of emails	**Number of texts**
Monday	12	5
Tuesday	8	6
Wednesday	10	3
Thursday	6	6
Friday	12	4

(a)

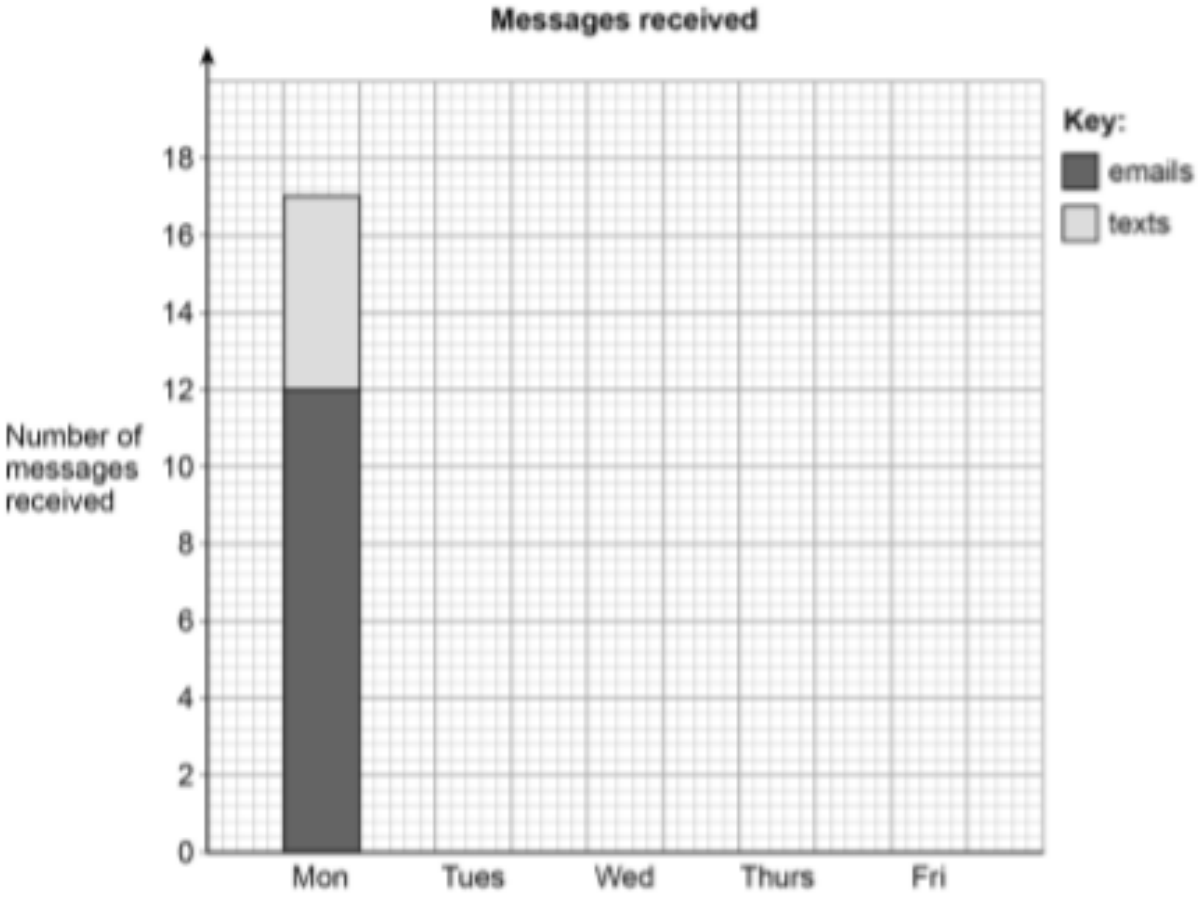

Sam draws a composite bar chart to represent the data.

He has drawn the bar for Monday.

Complete the chart.